Tender Heart High School
Sector: 33B, Chandigarh

Class: 5th
Date: 9.12.2024
Subject: General Knowledge
Teacher: Pooja Morwal

Unit: 7th (Brain Time)
Chapter: 64, 65

Good Morning Students today we will do some mental thinking skill which is inhance our thinking power and ability by doing maths and some puzzle so lets starts the topics.

64 MIND MANGLING

A. Put a cross (×) on the odd figure in each set.

1. 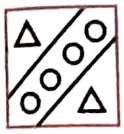
(a)
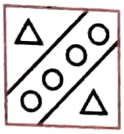
(b)
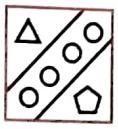
(c) ×
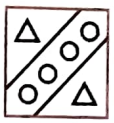
(d)

2. 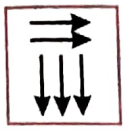
(a)
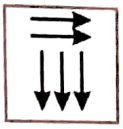
(b)
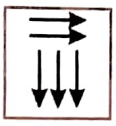
(c)
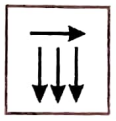
(d) ×

B. Which letter will complete the following words?

1. 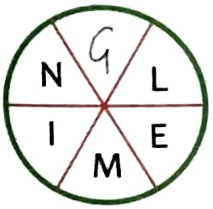

Mingle
Hint: To mix

2. 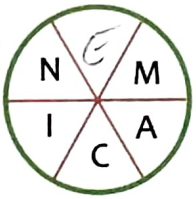

Cinema
Hint: Movie

3. 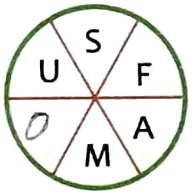

Famous
Hint: Well Known

4. 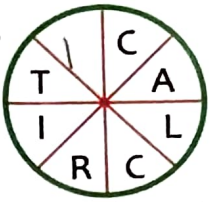

Critical
Hint: Very Serious

5. 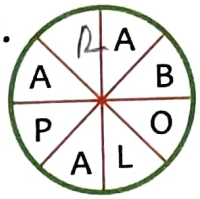

Parabola
Hint: Curve

6. 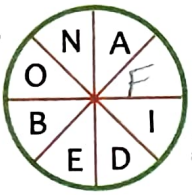

Bonafide
Hint: Genuine

C. Draw the next figure in each blank box.

1. 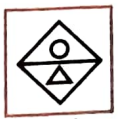
(a)
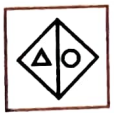
(b)
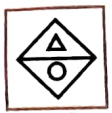
(c)
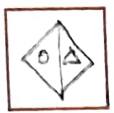
(d)

2. 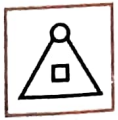
(a)
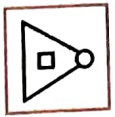
(b)
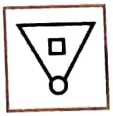
(c)
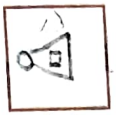
(d)

3. 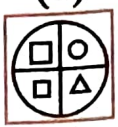
(a)
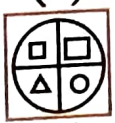
(b)
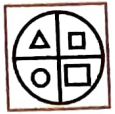
(c)
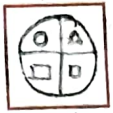
(d)

65 VENN DIAGRAMS

A. A venn diagram is a visual tool used to show the differences and similarities between different sets of objects or numbers. Look at the diagrams below and answer the following questions.

Q. How may flowers are there that have six petals?

(i) 7

(ii) 4

(iii) 8

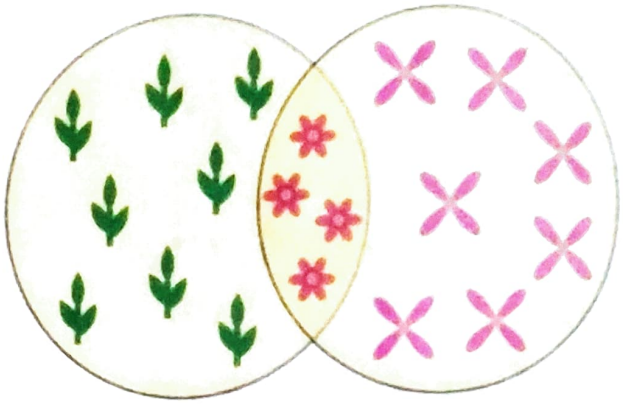

B.

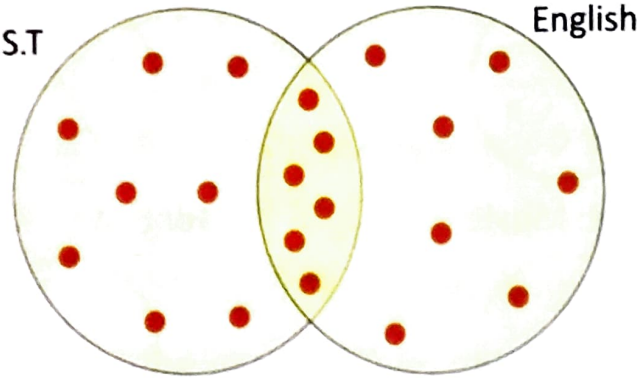

Q. How many students like only S.st?

(i) 6

(ii) 7

(iii) 8

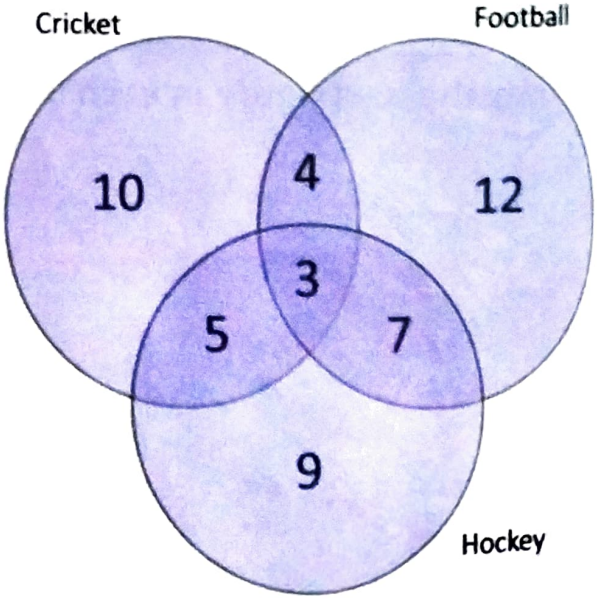

C.

(i) How many students like to play only football? 12

(ii) How many students like to play only cricket? 10

(iii) How many students like to play only hockey? 9

(iv) How many students like to play hockey and football but not the cricket? 7

(v) How many students like to play all three sports? 3

(vi) How many students like to play football and cricket not hockey? 4